Lennie's Learning Box

www.lenniebowski.com

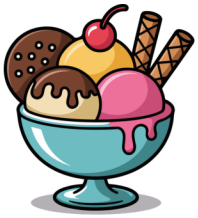
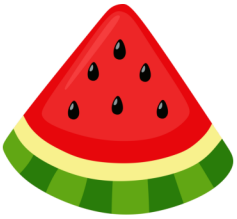
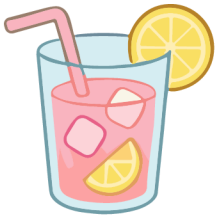

Solve the puzzle! What does each treat equal?

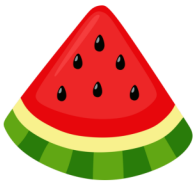 + 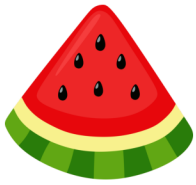 = 10

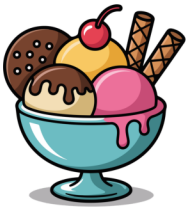 + 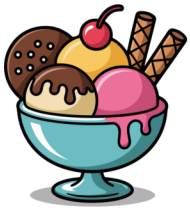 = 8

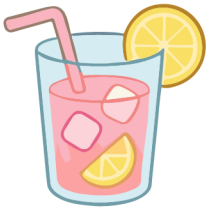 + 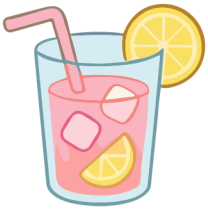 = 6

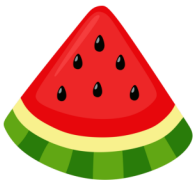 + 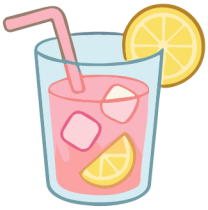 = ☐

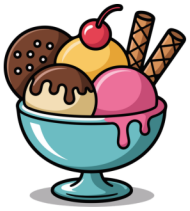 + 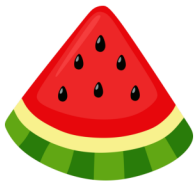 = ☐

Lennie's Learning Box

Lennie's Learning Box

www.lenniebowski.com

Count together and write

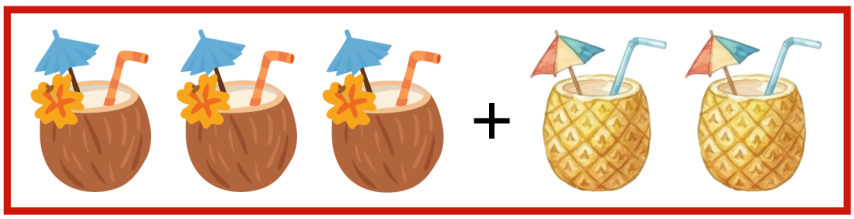

\+ =

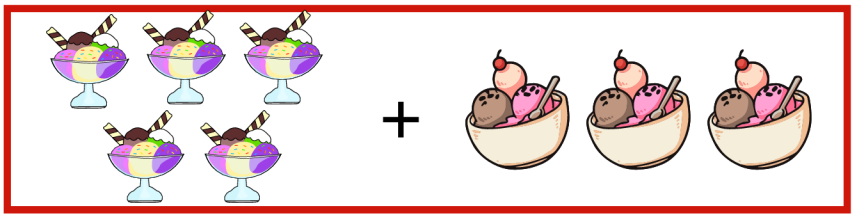

\+ =

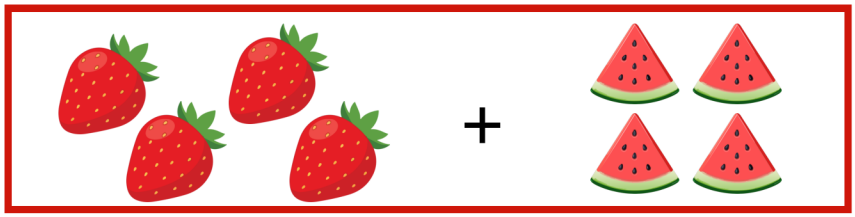

\+ =

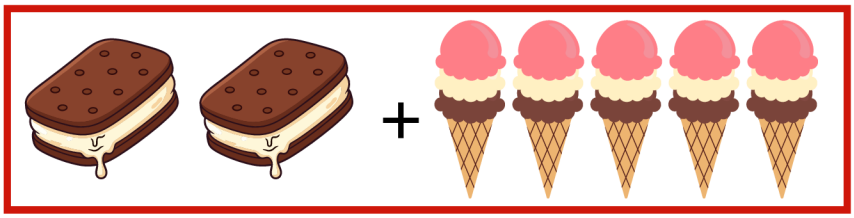

\+ =

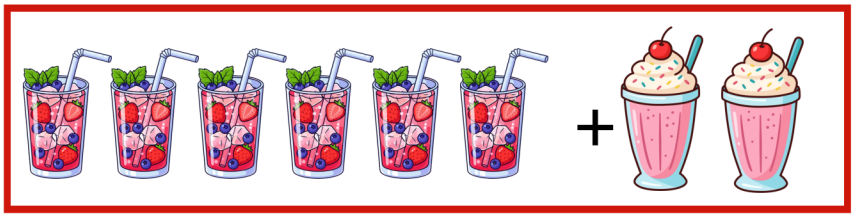

\+ =

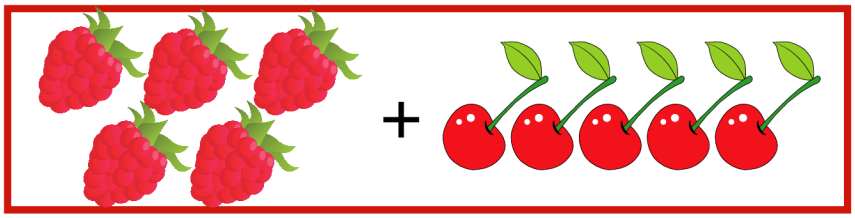

\+ =

Lennie's Learning Box

Lennie's Learning Box

www.lenniebowski.com

Count the treats. Write the number that is 1 less on the left, and 1 more on the right

one less		one more
	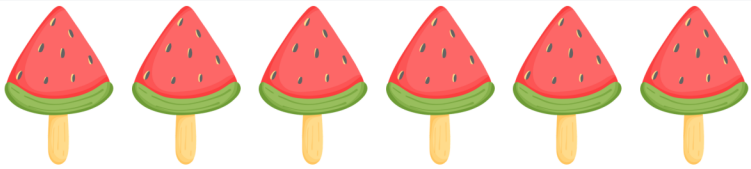	
	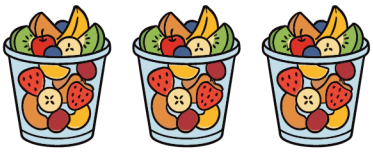	
	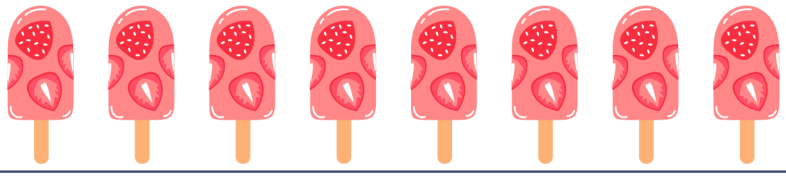	
	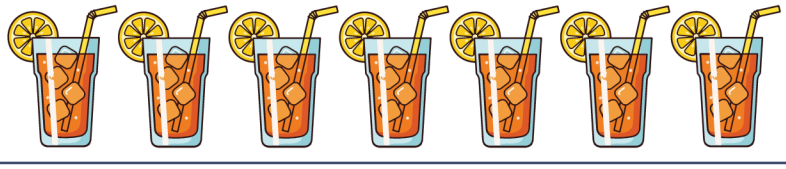	
	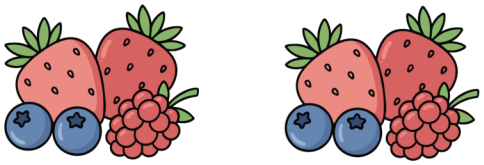	
	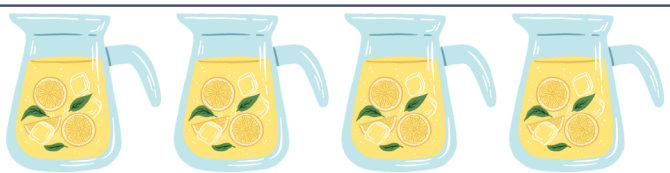	
	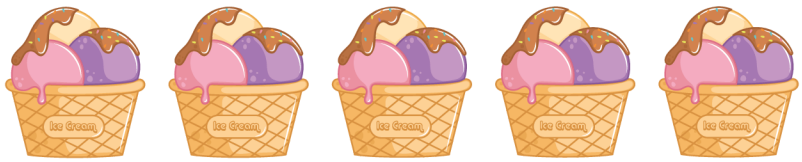	

Lennie's Learning Box