Lennie's Learning Box

www.lenniebowski.com

Count the BBQ foods and write the equations

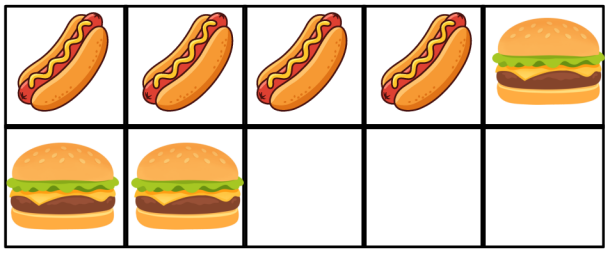

☐ + ☐ = ☐

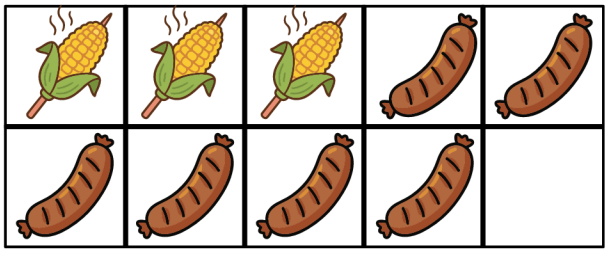

☐ + ☐ = ☐

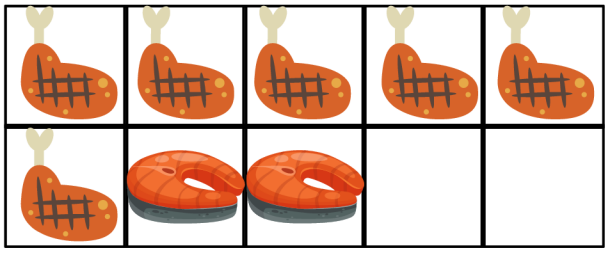

☐ + ☐ = ☐

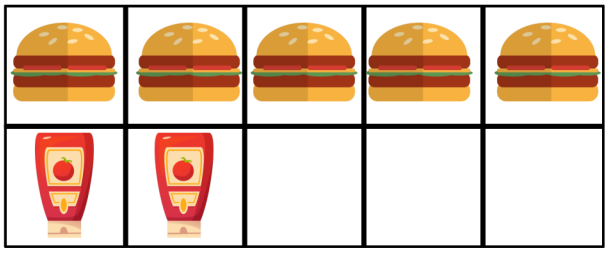

☐ + ☐ = ☐

Lennie's Learning Box

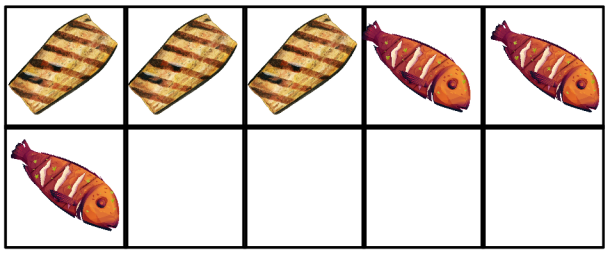

☐ + ☐ = ☐

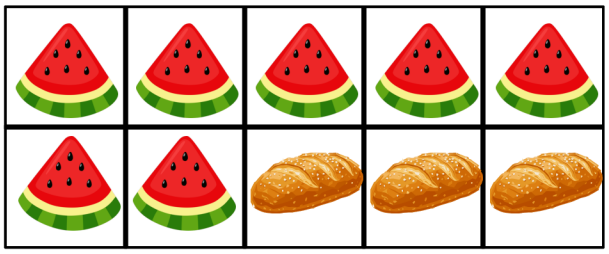

☐ + ☐ = ☐

Lennie's Learning Box

www.lenniebowski.com

Fill in the missing numbers in the BBQ line

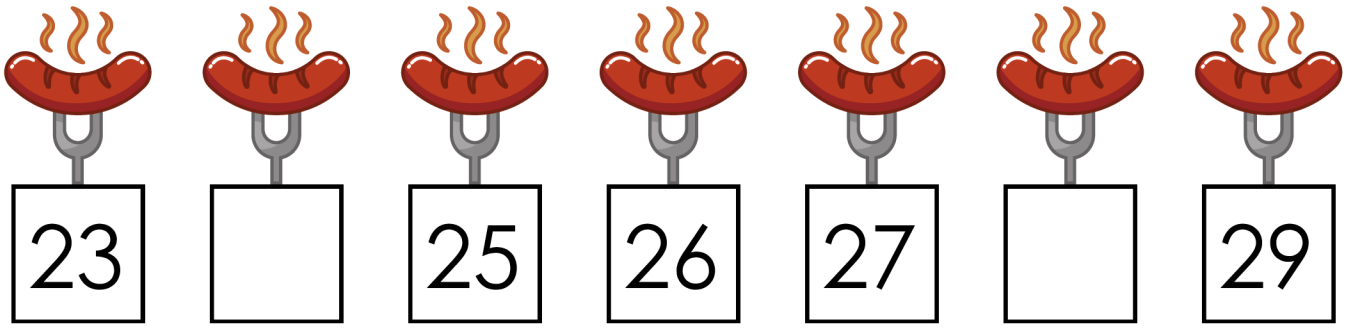

23 | | 25 | 26 | 27 | | 29

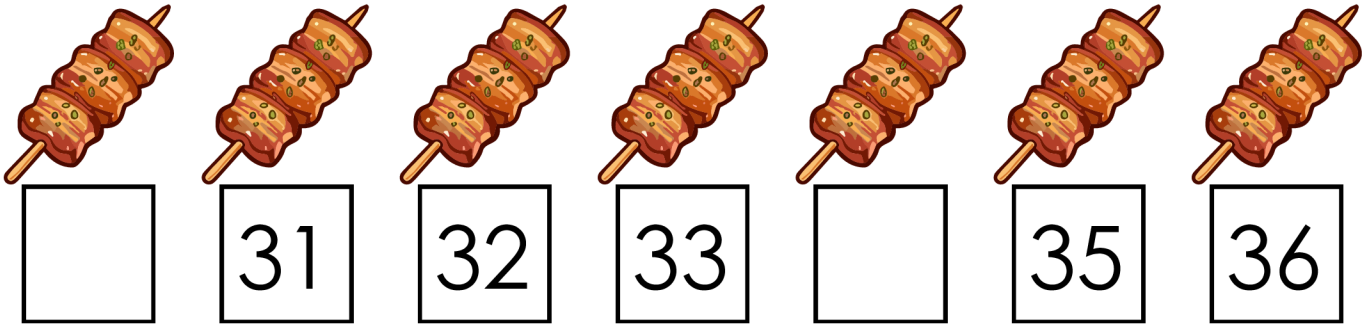

| | 31 | 32 | 33 | | 35 | 36

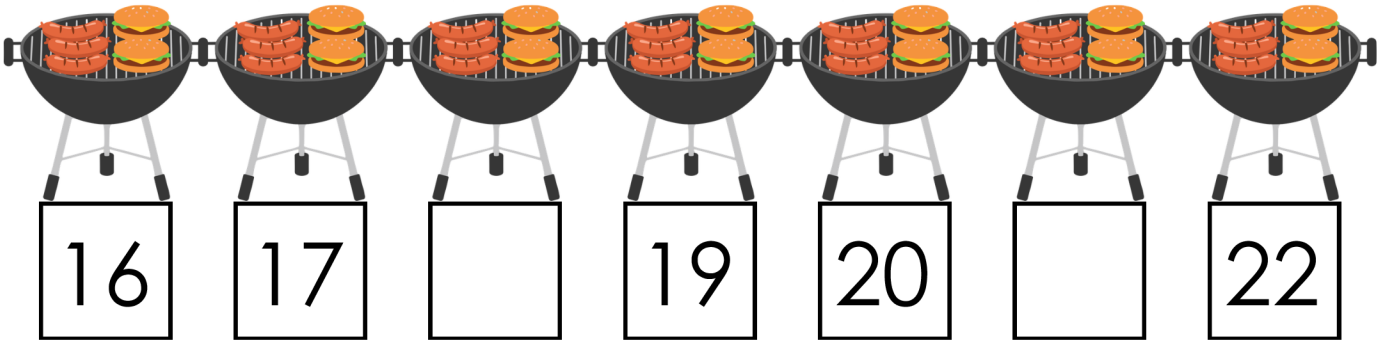

16 | 17 | | 19 | 20 | | 22

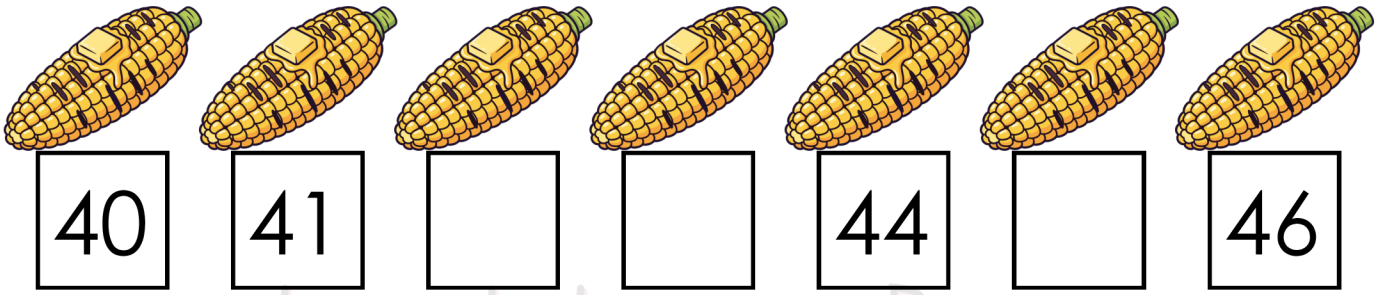

40 | 41 | | | 44 | | 46

Lennie's Learning Box

Lennie's Learning Box

www.lenniebowski.com

Put the numbers in order from the smallest to the largest

Example:

3, 6, 2, 8

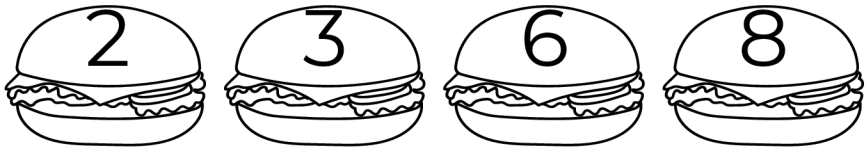

5, 12, 8, 17

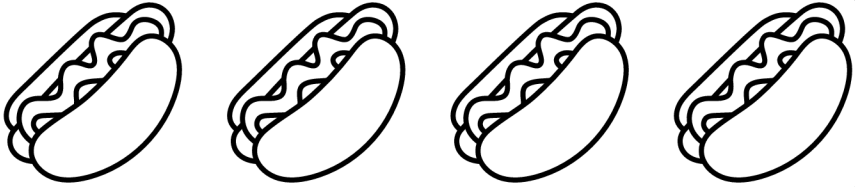

4, 15, 11, 19

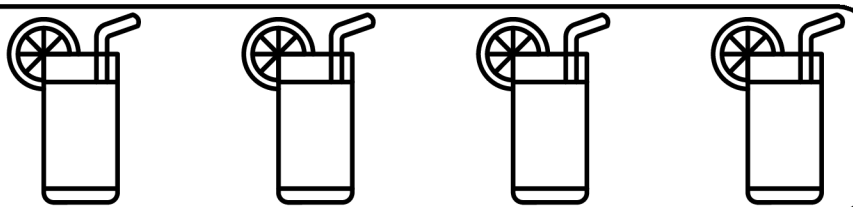

10, 7, 18, 12

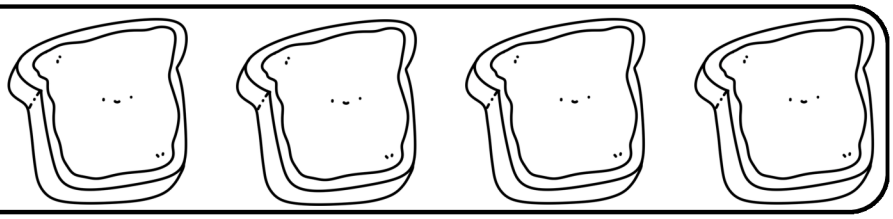

6, 13, 17, 8

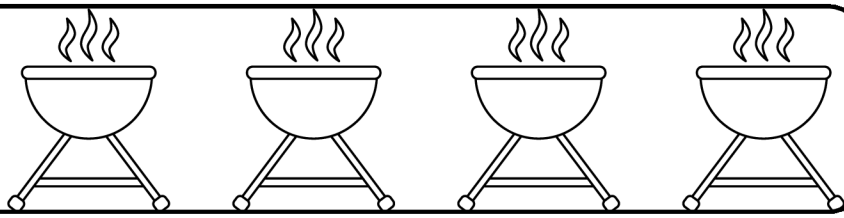

16, 9, 4, 8

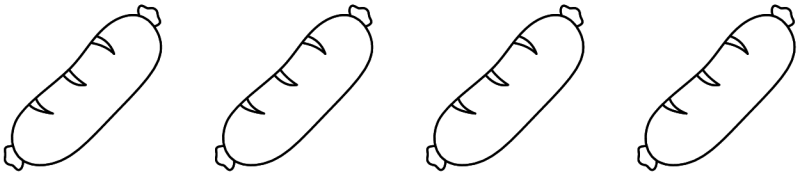

Lennie's Learning Box